Name: _____ Score: _____

Morning Math

Today is: _____

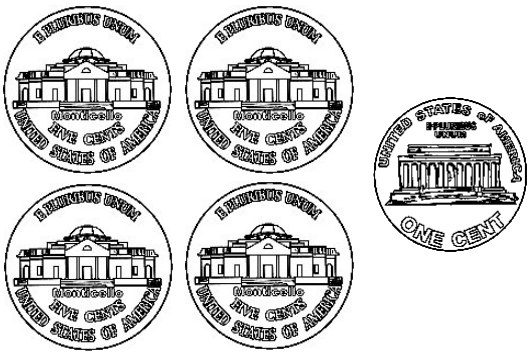

How much?

_____ ¢

Write the number your teacher reads:

_____

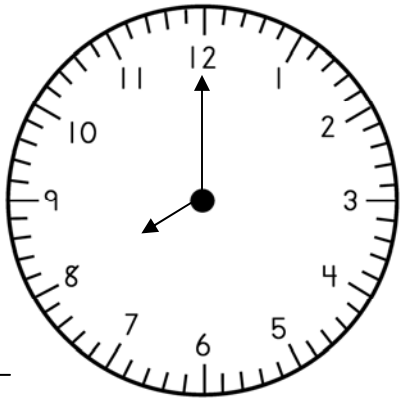

Time:

_____ : _____

What month comes next?

February, _____

Mom has 8 roses. She gives 3 to a friend. How many roses are **left**? Draw 8 roses and cross out 3. Write and solve the problem.

$$\begin{array}{r} 7 \\ +\ 7 \\ \hline \end{array} \qquad \begin{array}{r} 5 \\ +\ 0 \\ \hline \end{array}$$

Yesterday was:

_____

©2007, 2011EducationCreations

Name: _____ Score: _____

Math Homework

Please fill in the missing numbers to write the numbers backward from 10.

10		8							

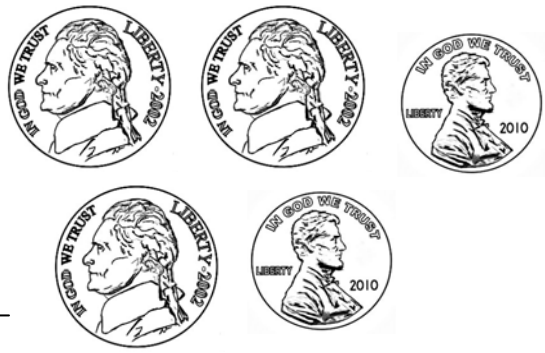

How much?

_____ ¢

Circle the greatest number:

28 20 41

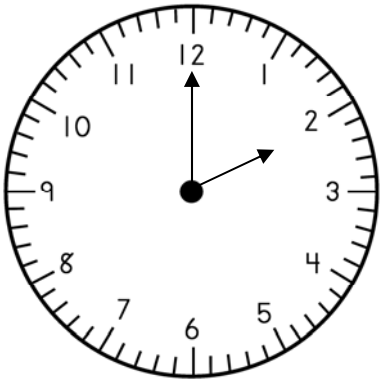

Time:

_____ : _____

What day comes **next**?

Thursday, _____

Judy has 3 dimes. Her dad gives her 2 more dimes. How many dimes does she have **in all**? Draw 3 dimes plus 2 more dimes. Write and solve the problem.

$$\begin{array}{r} 4 \\ +\ 4 \\ \hline \end{array} \qquad \begin{array}{r} 9 \\ +\ 5 \\ \hline \end{array}$$

Tomorrow will be:

_____

_____

©2007, 2011EducationCreations

Name: _____ Score: _____

Morning Math

Today is: _____

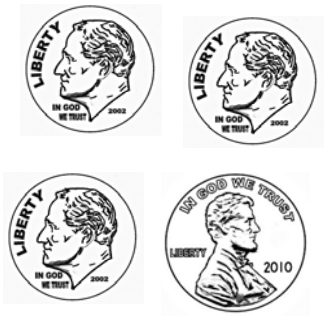

How much?

_____ ¢

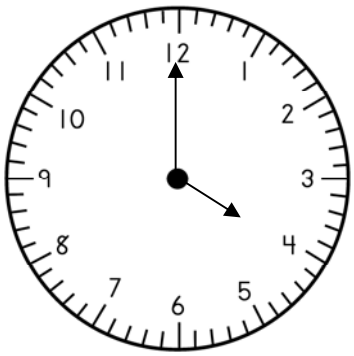

What time is it?

_____ : _____

Please use the graph to answer the questions.

Rainy Days

March										
April										
May										

- How many rainy days were there in March? _____
- How many rainy days were there in April? _____
- How many rainy days were there in May? _____

©2007, 2011EducationCreations

Name: _____ Score: _____

Math Homework

Today is: _____

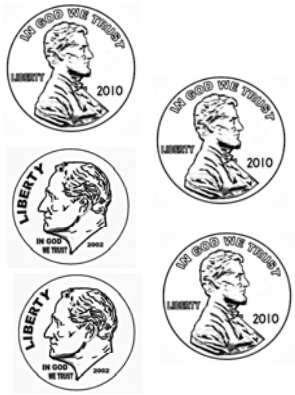

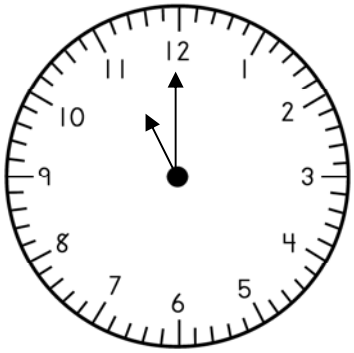

How much?

_____ ¢

What time is it?

_____ : _____

There are 6 candy canes. Jim takes 2 of them. How many candy canes are **left**? Draw 6 candy canes. Cross out 2.

6 - 2 = _____

Please finish:

7, 8, 9, ____ , ____ , ____

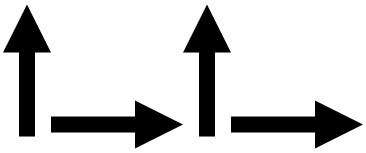

What comes next?

_____

9 + 4 = _____

7 - 3 = _____

©2007, 2011EducationCreations

Name: _____ Score: _____

Morning Math

Today is: _____

_____

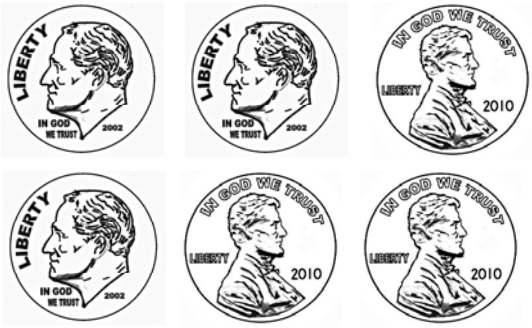

How much?

_____ ¢

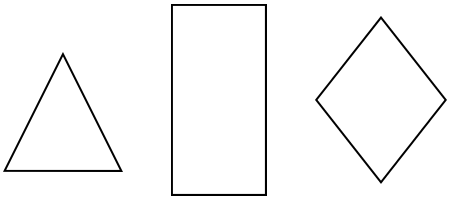

Color the rectangle red:

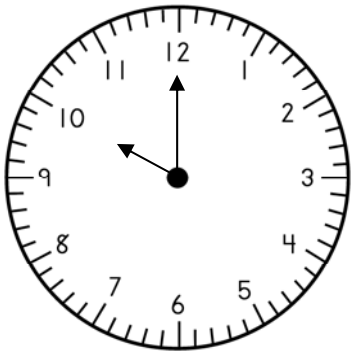

Write >, <, or =

2 + 6 ◯ 7

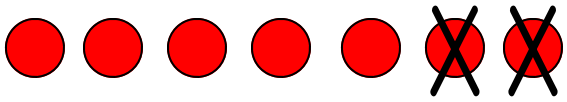

What time is it?

_____ : _____

4¢
+ 5¢
_____

8
+ 6
_____

7
− 2
_____

Count by 2's and fill in the missing numbers:

2 ( ) 6 ( ) ( ) 12 ( ) ( ) 18 ( )

©2007, 2011EducationCreations

Name: _____ Score: _____

Math Homework

Today is: _____

How much?

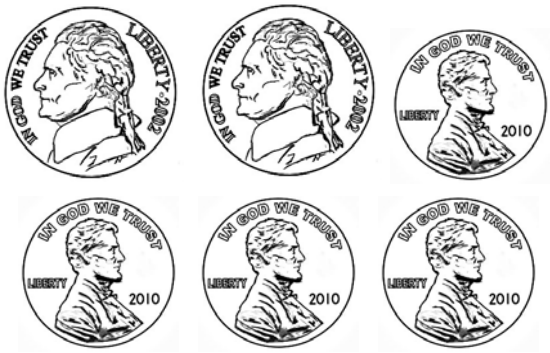

_____ ¢

Color the diamond blue:

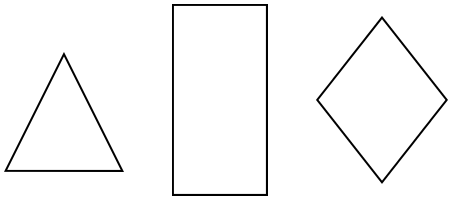

Write >, <, or =

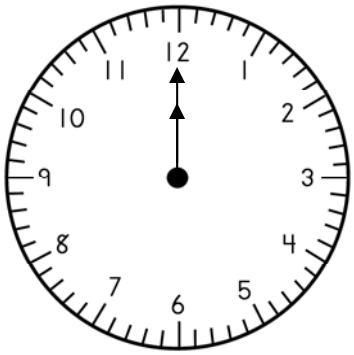

4 + 6 ◯ 8

What time is it?

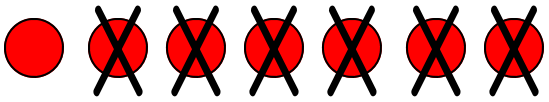

_____ : _____

3¢
+ 2¢
_____

6
+ 9
_____

7
− 6
_____

Count by 2's and fill in the missing numbers:

◯ 4 ◯ 8 10 ◯ ◯ 16 ◯ ◯

©2007, 2011EducationCreations

Name: _____ Score: _____

Morning Math

Today is: _____

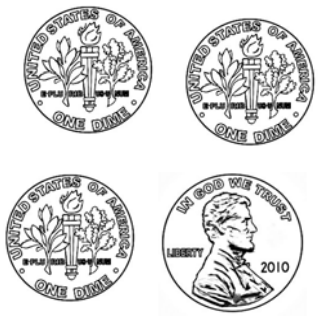

How much?

_____ ¢

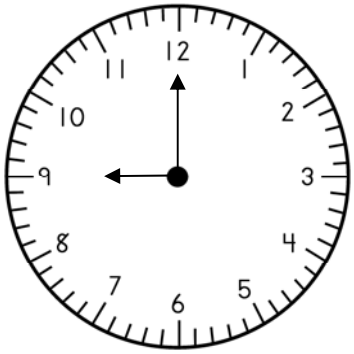

What time is it?

_____ : _____

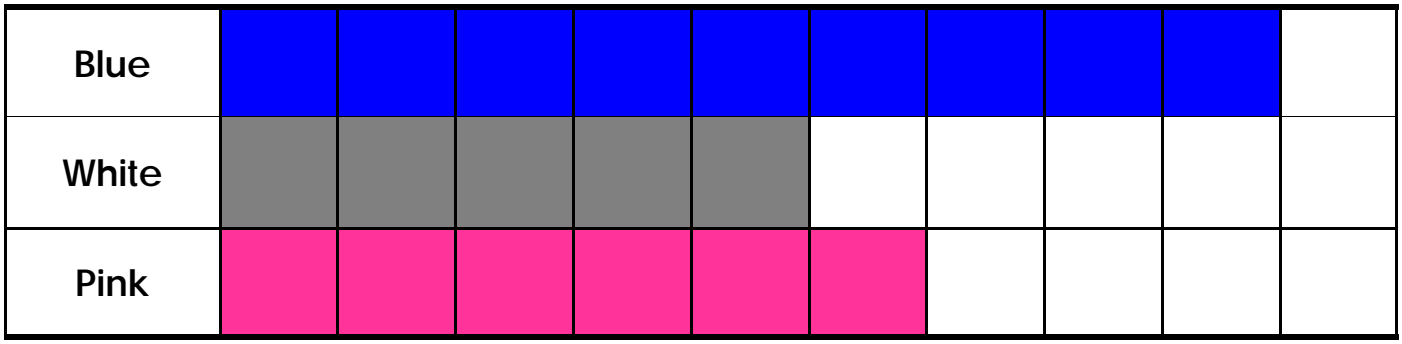

Please use the graph to answer the questions.

Bedroom Colors

- How many children have blue bedrooms? _____
- How many children have white bedrooms? _____
- How many children have pink bedrooms? _____

©2007, 2011EducationCreations

Name: _____ Score: _____

Math Homework

Today is: _____

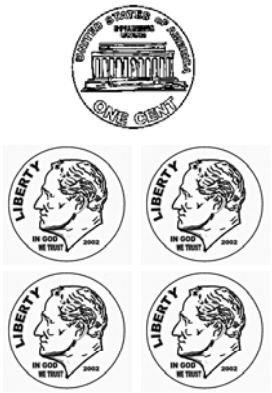

How much?

_____ ¢

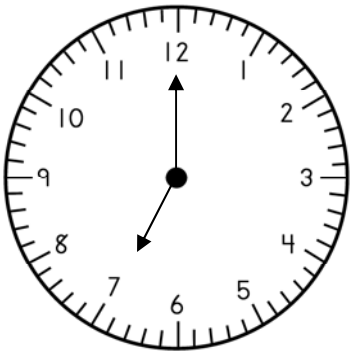

What time is it?

_____ : _____

Nick has 7 pennies. His mom gives him 6 more pennies. How many pennies does Nick have **in all**? Draw 7 pennies plus 6 more.

7 + 6 = _____

Please finish:

9, 8, 7, _____, _____, _____

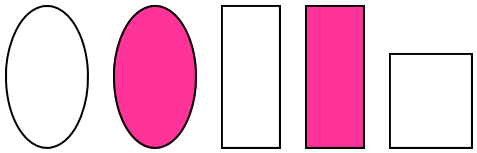

What comes next?

_____

8 + 8 = _____

6 - 3 = _____

©2007, 2011EducationCreations

Name: _____ Score: _____

Morning Math

Today is: _____

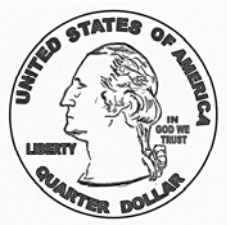

Write the value.

= _____ ¢

Write the number your teacher reads:

_____

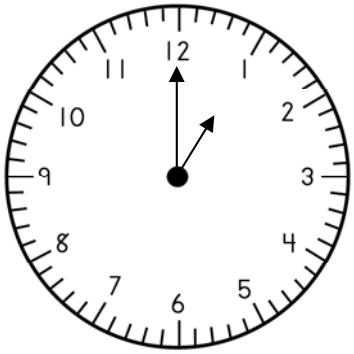

What time is it?

_____ : _____

Which of these months comes next? Write it on the line.

July	April	June

May, _____

Draw 3 dogs. Draw 3 cats. Draw 3 birds. Count all the animals. How many animals are there **in all**? Write and solve the problem.

_____

$$\begin{array}{r} 5 \\ +\ 9 \\ \hline \end{array} \qquad \begin{array}{r} 7 \\ +\ 2 \\ \hline \end{array}$$

Yesterday was:

_____

©2007, 2011EducationCreations

Name: _____ Score: _____

Math Homework

Please fill in the missing numbers to write the numbers backward from 10.

		8			5				

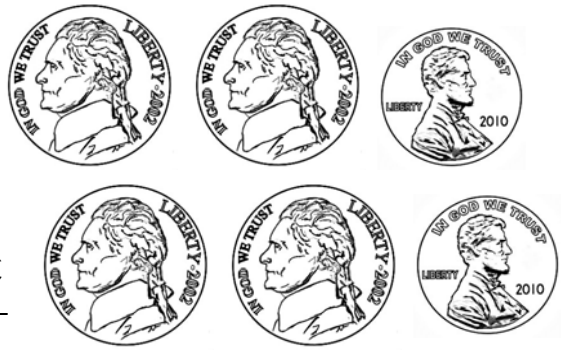

How much?

_____ ¢

Mark the least number:

44 ○ 35 ○ 41 ○

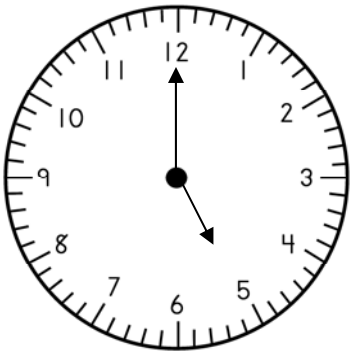

What time is it?

_____ : _____

What day comes **next**?

Wednesday, _____

Draw 5 red fish. Draw 3 blue fish. Draw 3 green fish. Count all the fish. How many fish **in all**? Write the problem and solve it.

_____

$$\begin{array}{r} 7 \\ +\ 8 \\ \hline \end{array} \qquad \begin{array}{r} 6 \\ +\ 4 \\ \hline \end{array}$$

Tomorrow will be:

_____

_____

©2007, 2011EducationCreations