Name: _____ Score: _____

Daily Work

Today is: _____

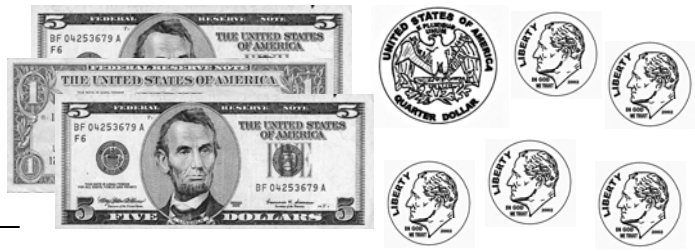

How much?

_____

Write the number that is one hundred more than 1,219.

_____

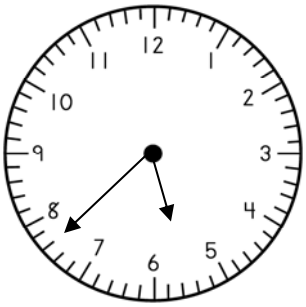

What is the time?

- It is morning.

_____

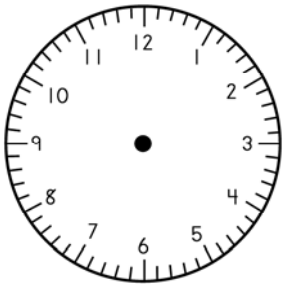

Show 11:07

Round to nearest hundred.

2,163 _____

Please order these numbers from least to greatest:

4,154	4,095	4,315	4,102	4,212

_____ _____ _____ _____ _____

Please mark all numbers that are odd:

○ 3,546 ○ 6,118 ○ 2,213 ○ 6,821 ○ 4,335

Please circle the nouns in this sentence.

Underneath the enormous oak tree there sat a frightened rabbit.

Please edit and rewrite the sentence correctly on the lines.

mrs elizabeth m terry settled into her seat for her fligt to las vegas nevada

_____

_____

©2010EducationCreations

Name: _____ Score: _____

Daily Work

Today is: _____

How much?

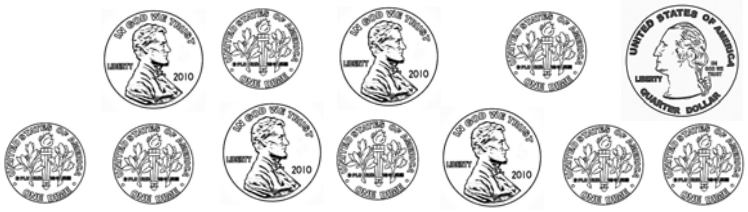

_____

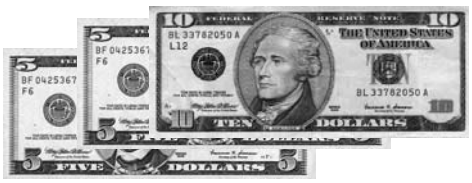

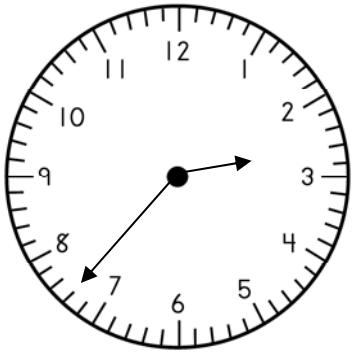

What is the time?

- It is morning.

_____

Please solve:

N + 714 = 1,062 N = _____

What is the missing number?

344, 335, _____, 317

Anita is driving to her friend's house. She lives 1,023 miles away. She would like to reach her friend's house in three days. How many miles must she average to arrive by the end of the third day?

Anita needs to average _____ miles a day.

Please add adjectives to make this sentence more interesting.

Julie watched the _____ squirrel as it grabbed the _____ nut.

Please circle the correct word choices:

- (A An) incredible sound came from below the porch!
- Hank felt (a an) strange sensation brush against his leg.
- Suddenly (a an) giant raccoon bolted away from his yard.

©2010EducationCreations

Name: _____ Score: _____

Daily Work

Today is: _____

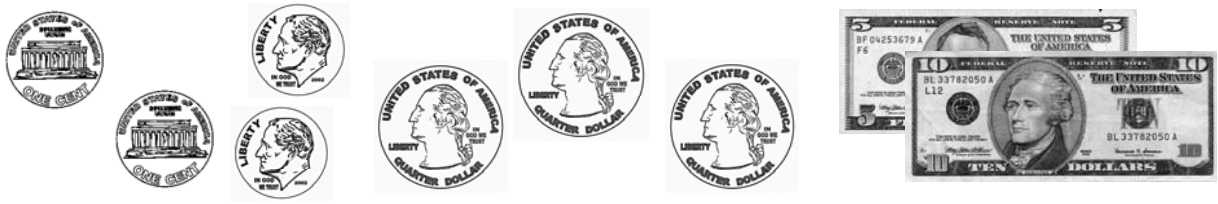

How much?

_____

How many eggs in 6 dozen?

_____

Please solve:

1,530 − N = 859 N = _____

How many dimes in nine dollars?

_____

Use > , < or =:

3,017 ◯ 3,090 3 x 9 x 7 ◯ 43 x 4

Mrs. Herman bought a new computer for her son. The cost of the computer was $1,219.43. She had $3,040.28 in the bank. How much will she have left after her purchase? Please show all work!

Answer: _____

Please solve:

4,210 − 784 = _____ 8 x 5 x 2 x 4 = _____

$$\begin{array}{r} 235 \\ \times \quad 6 \\ \hline \end{array}$$

Please circle the compound words in this sentence.

Before Ann's mom gets a headache, Ann needs to stop playing her tuba!

Please write an antonym for each underlined word.

Soon, Benjamin will arrive at his destination.

_____ _____

©2010EducationCreations

Name: _____ Score: _____

Daily Work

Today is: _____

Please finish:

172, 162, 152, _____ , _____ , _____ , _____

What is one more than 4,149?

_____

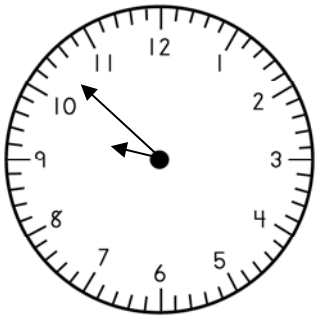

What time is it?

- It is night.

_____

How much? 13 quarters, 9 dimes, 18 pennies?

_____

What number comes before?

_____ 3,300

What number comes after?

2,999 _____

Write the thousand number on the line:

642,180 _____

Use the calendar to answer the questions:

June

SUN	MON	TUE	WED	THU	FRI	SAT
			1	2	3	4
5	6	7	8	9	10	11
12	13	14	15	16	17	18
19	20	21	22	23	24	25
26	27	28	29	30		

What is the date of the 2nd Thursday? _____

What day of the week is June 20th? _____

It is June 8th, what will the date be in 8 days? _____

How many Fridays are in June? _____

Please circle the correct word choice in this sentence.

Randy can run (fast faster fastest) than his brother.

Please edit and rewrite the sentence correctly on the lines.

did you fly or driv to boston massachusetts ask mr parks

_____

_____

©2010EducationCreations

Name: _____ Score: _____

Daily Work

Today is: _____

Using the highest valued bills and coins, draw to show $26.57.

It is February. 3 months ago was: _____	Please solve: 4,842 − N = 3,955 N = _____
Write two hundred thirty-seven thousand in digits. _____	Use > , < or = to make the sentence true: 134 ◯ 12 x 5 x 2 + 14 − 8 + 15 − 7

$$\begin{array}{r} 45{,}935 \\ +\ 28{,}556 \\ \hline \end{array} \qquad \begin{array}{r} 60{,}100 \\ -\ 48{,}756 \\ \hline \end{array} \qquad 5\overline{)685} \qquad \begin{array}{r} 64 \\ \times\ 37 \\ \hline \end{array}$$

Please change the underlined words to pronouns.

Samantha and Jack gave Nancy and Bill free tickets to a soccer game.

_____ _____

Please circle the adjectives in the sentence.

A growling dog caused the frightened boy to climb over the picket fence.

©2010EducationCreations