Name: _____ Score: _____

Morning Math

Today is: _____

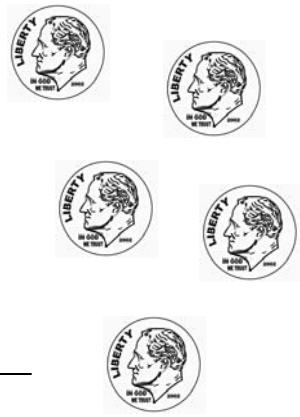

How much?

_____ ¢

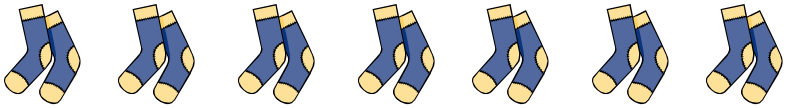

- Circle the pairs of socks.

How many socks are in one pair? _____

How many pairs of socks are there? _____

Circle the greatest number:

19 17 23

24 26 20

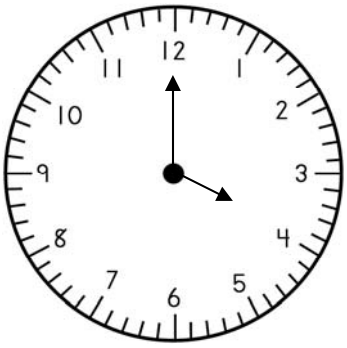

What time is it?

_____ : _____

$$\begin{array}{r} 6 \\ +\ 3 \\ \hline \end{array} \qquad \begin{array}{r} 4 \\ +\ 2 \\ \hline \end{array} \qquad \begin{array}{r} 7 \\ -\ 2 \\ \hline \end{array} \qquad \begin{array}{r} 5 \\ -\ 2 \\ \hline \end{array}$$

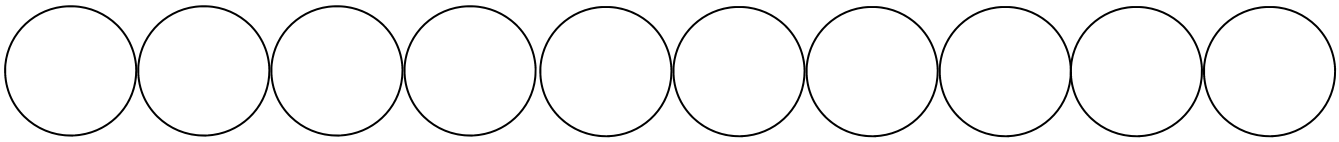

- Write the numbers from 1 to 10.
- Color the number that comes after 8 blue.

©2007, 2011EducationCreations

Name: _____ Score: _____

Morning Math

Today is: _____

How much?

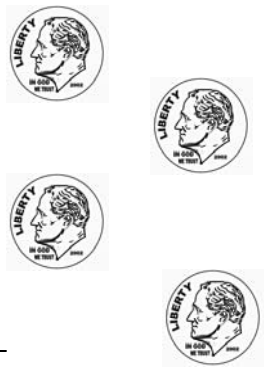

_____ ¢

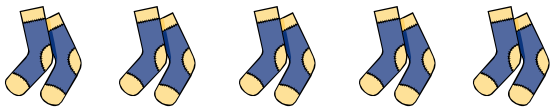

- Circle the pairs of socks.

How many socks are in one pair? _____

How many pairs of socks are there? _____

Circle the greatest number:

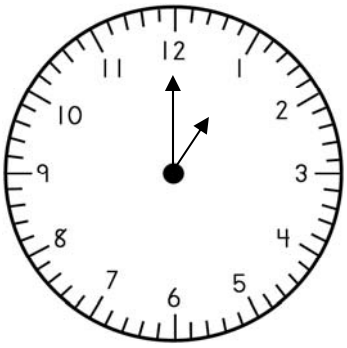

21 17 25

23 13 22

What time is it?

_____

$$\begin{array}{r} 8 \\ +\ 1 \\ \hline \end{array} \qquad \begin{array}{r} 5 \\ +\ 2 \\ \hline \end{array}$$

$$\begin{array}{r} 8 \\ -\ 4 \\ \hline \end{array} \qquad \begin{array}{r} 6 \\ -\ 1 \\ \hline \end{array}$$

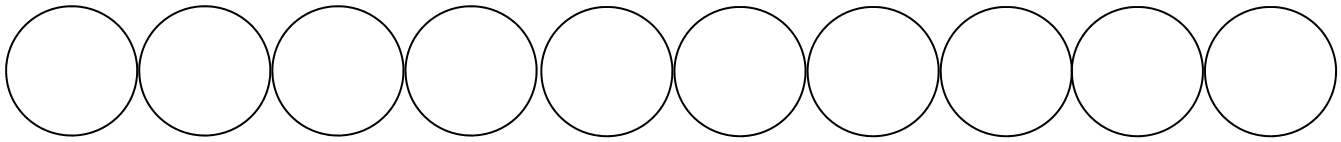

- Write the numbers from 1 to 10.
- Color the number that comes before 6 blue.

©2007, 2011EducationCreations

Name: _____ Score: _____

Morning Math

Today is: _____

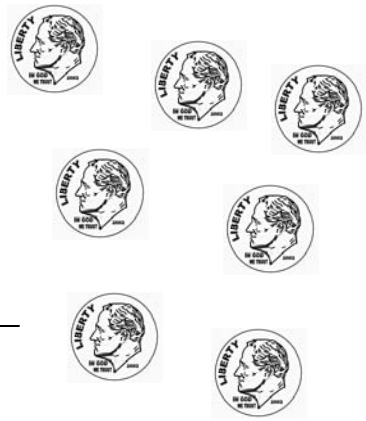

How much?

_____ ¢

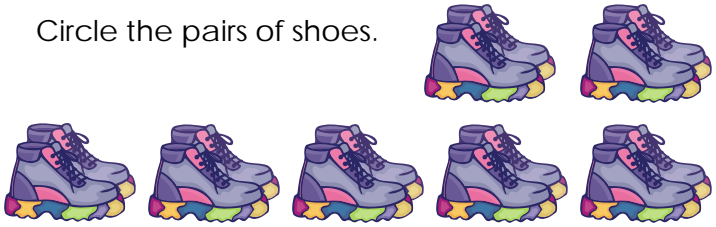

- Circle the pairs of shoes.

How many pairs of shoes are there?_____

How many shoes in all? _____

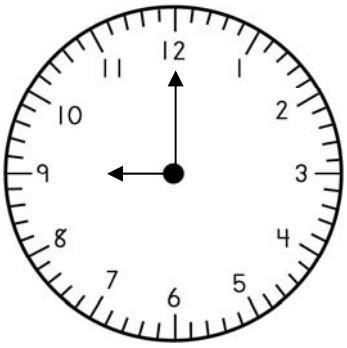

Circle the least number:

32 26 20

30 25 28

What time is it?

_____ : _____

$$\begin{array}{r} 5 \\ +\ 4 \\ \hline \end{array} \qquad \begin{array}{r} 4 \\ +\ 4 \\ \hline \end{array} \qquad \begin{array}{r} 8 \\ -\ 6 \\ \hline \end{array} \qquad \begin{array}{r} 4 \\ -\ 1 \\ \hline \end{array}$$

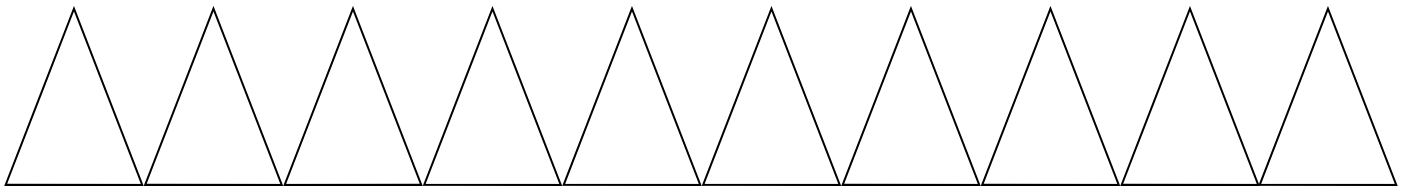

- Write the numbers from 11 to 20. Color the number that comes between 17 and 19 blue.

©2007, 2011EducationCreations

Name: _____ Score: _____

Homework Math

Today is: _____

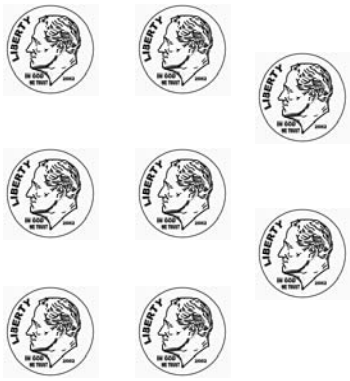

How much?

_____ ¢

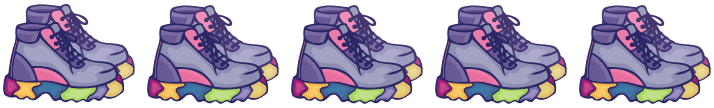

- Circle the pairs of shoes.

How many pairs of shoes are there?_____

How many shoes in all? _____

Circle the least number:

28 27 30

22 29

23

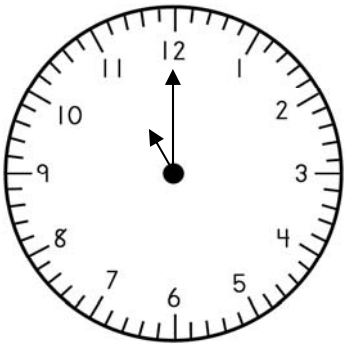

What time is it?

_____ : _____

7 + 2	4 + 3

7 − 5	8 − 2

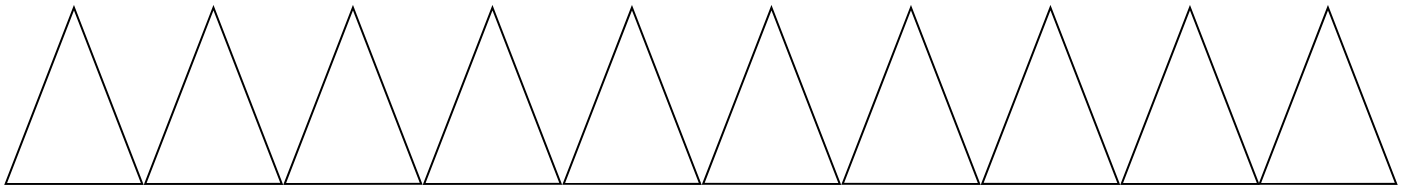

- Write the numbers from 11 to 20. Color the number that comes between 13 and 15 red.

©2007, 2011EducationCreations

Name: _____ Score: _____

Morning Math

Today is: _____

6 ducks are in the pond. 3 more ducks fly to the pond. How many ducks are in the pond in all? *Please circle the clue words.*
Please write and solve this problem.

There are _____ ducks in the pond in all.

Please color to show:

- 7 kids like lemonade.
- 5 kids like cherry juice.
- 3 kids like grape juice.

lemonade							
cherry							
grape							

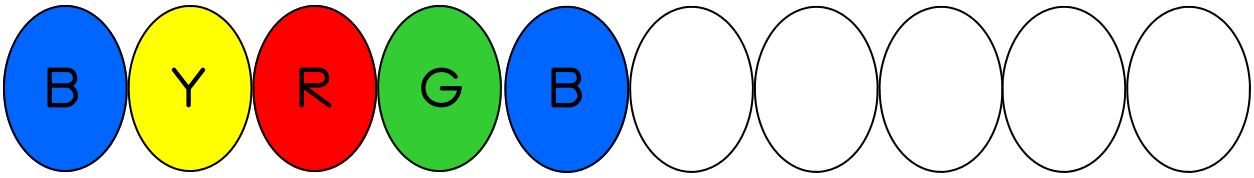

Please continue the pattern.

Please put these numbers in order from least to greatest.

29 33 22 26

_____ _____ _____ _____

3 + 5	4 + 2	6 - 3	7 - 2

©2007, 2011EducationCreations

Name: _____ Score: _____

Homework Math

Today is: _____

9 people are in line for a ride. 3 people get on the ride. How many people are left in line?
Please circle the clue words.
Please write and solve this problem.

There are _____ people left in line.

Please color to show:

- 2 kids like cranberry juice.
- 7 kids like apple juice.
- 5 kids like orange.

cranberry							
apple							
orange							

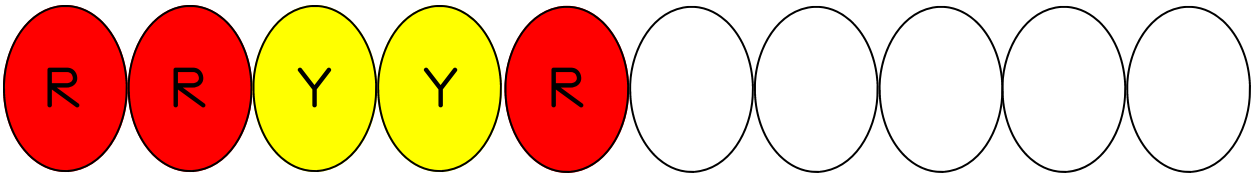

Please continue the pattern.

Please put these numbers in order from least to greatest.

20 24 34 29

_____ _____ _____ _____

5	3	5	7
+ 5	+ 2	- 4	- 3
_____	_____	_____	_____

©2007, 2011EducationCreations

Name: _____ Score: _____

Morning Math

Today is: _____

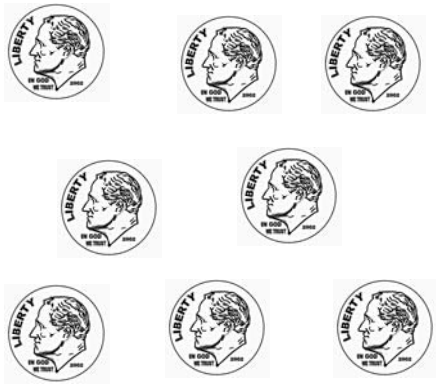

How much?

_____ ¢

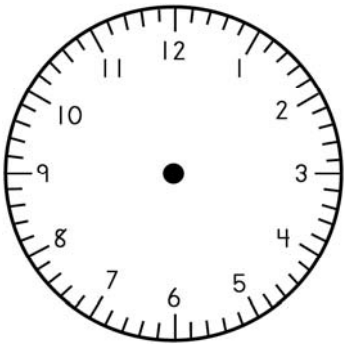

Draw the hands to show 9:00.

Use only 2 of the digit cards to write the largest **two digit** number you can make.

3 6 0 _____

Write the numbers your teacher reads to you:

A: _____ B: _____

$$\begin{array}{r} 8 \\ +\ 2 \\ \hline \end{array} \qquad \begin{array}{r} 6 \\ +\ 1 \\ \hline \end{array} \qquad \begin{array}{r} 4 \\ -\ 3 \\ \hline \end{array} \qquad \begin{array}{r} 8 \\ -\ 5 \\ \hline \end{array}$$

Please finish:

18, 19, 20, _____ , _____

What comes next?

→ ↑ → ↑ ____ ____

©2007, 2011EducationCreations

Name: _____ Score: _____

Homework Math

Today is: _____

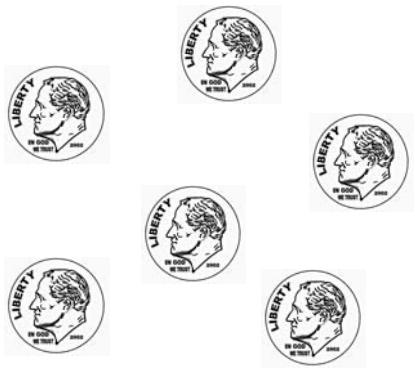

How much?

_____ ¢

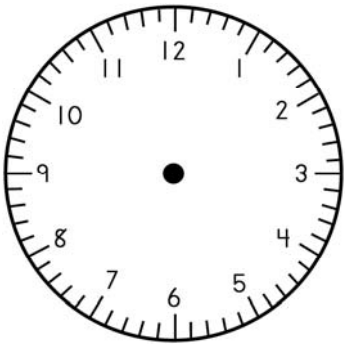

Draw the hands to show 3:00.

Use only 2 of the digit cards to write the largest **two digit** number you can make.

2 1 4 _____

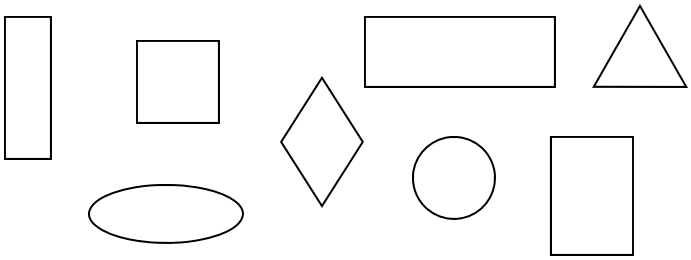

Color the rectangles blue.

$$\begin{array}{r} 4 \\ +\ 4 \\ \hline \end{array} \qquad \begin{array}{r} 6 \\ +\ 5 \\ \hline \end{array} \qquad \begin{array}{r} 5 \\ -\ 2 \\ \hline \end{array} \qquad \begin{array}{r} 7 \\ -\ 6 \\ \hline \end{array}$$

Please finish:

23, 24, 25, _____ , _____

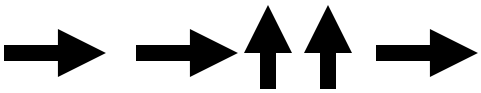

What comes next?

_____ _____

©2007, 2011EducationCreations

Name: _____ Score: _____

Morning Math

Today is: _____

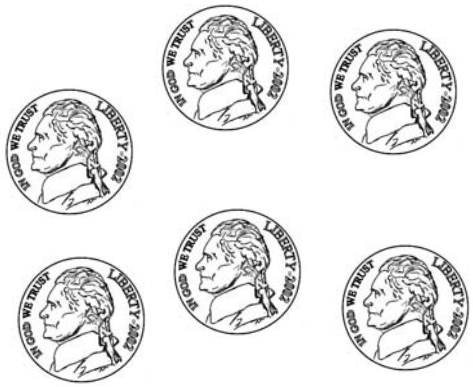

How much?

_____ ¢

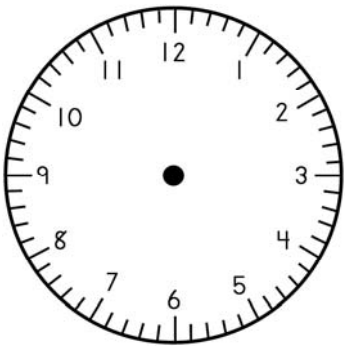

Draw the hands to show 7:00

$$\begin{array}{r} 6 \\ +\ 1 \\ \hline 7 \end{array}$$

Write 2 different addition problems that equal 7.

+ _____ + _____

$$\begin{array}{r} 8 \\ +\ 1 \\ \hline \end{array} \qquad \begin{array}{r} 4 \\ +\ 2 \\ \hline \end{array}$$

$$\begin{array}{r} 8 \\ -\ 4 \\ \hline \end{array} \qquad \begin{array}{r} 6 \\ -\ 1 \\ \hline \end{array}$$

- Write the numbers from 21 to 30.
- Color the even numbers green.

©2007, 2011EducationCreations

Name: _____ Score: _____

Homework Math

Today is: _____

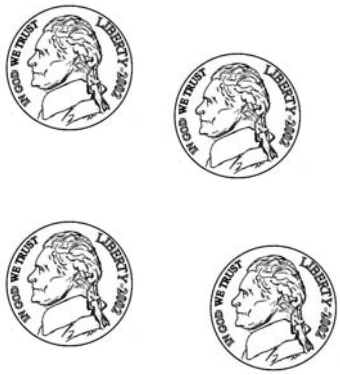

How much?

_____ ¢

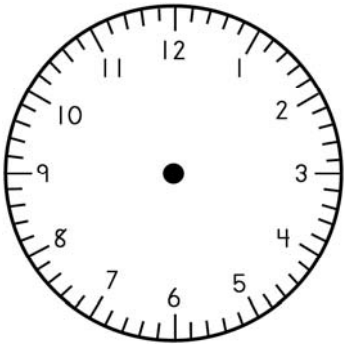

Draw the hands to show 10:00

$$\begin{array}{r} 7 \\ +\ 1 \\ \hline 8 \end{array}$$

Write 2 different addition problems that equal 8.

+ _____ + _____

$$\begin{array}{r} 3 \\ +\ 3 \\ \hline \end{array} \qquad \begin{array}{r} 4 \\ +\ 5 \\ \hline \end{array}$$

$$\begin{array}{r} 8 \\ -\ 3 \\ \hline \end{array} \qquad \begin{array}{r} 4 \\ -\ 2 \\ \hline \end{array}$$

- Write the numbers from 21 to 30.
- Color the odd numbers yellow.

©2007, 2011EducationCreations